Ticker Tape samples

Each gap = 0.02 seconds.
Find the the following for each tape,

a the time taken to make each strip
b the displacement
c the velocity

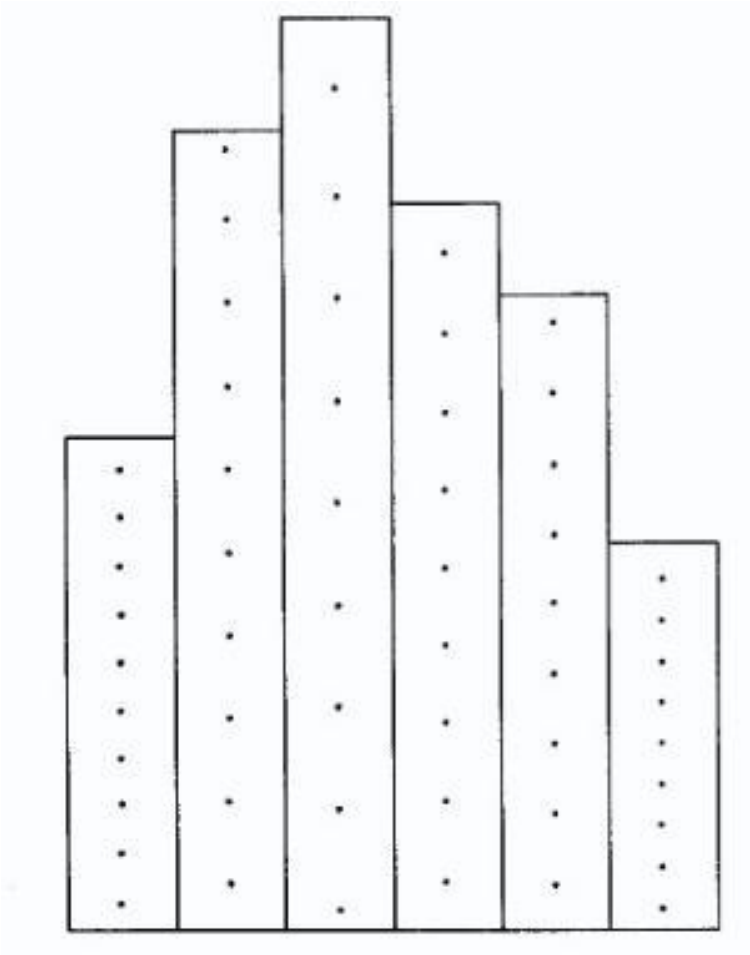

Use the following examples to explain acceleration and deceleration

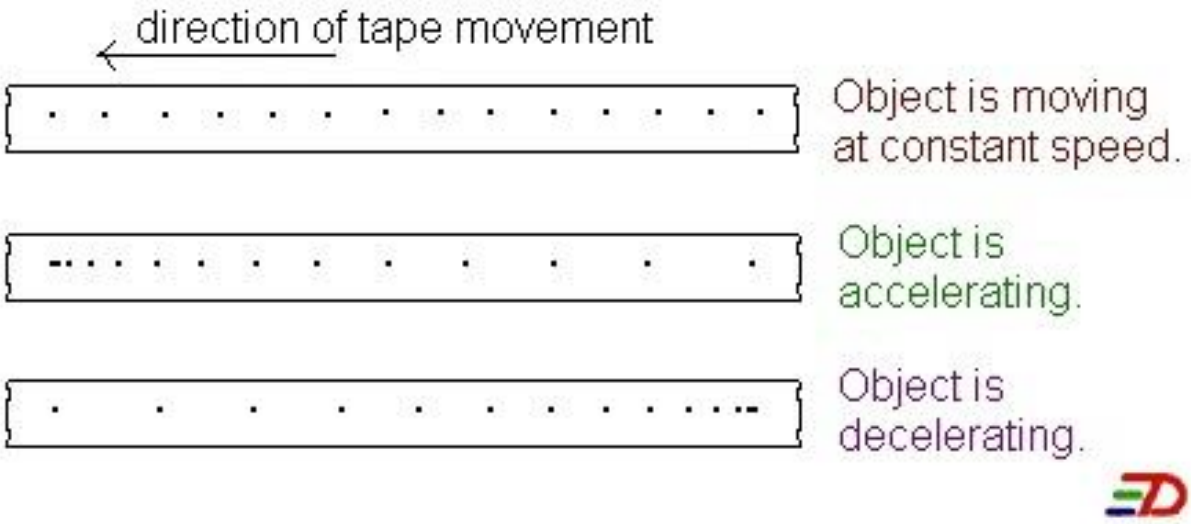